3D Match Up

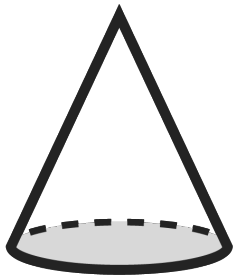

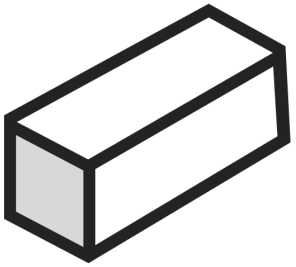

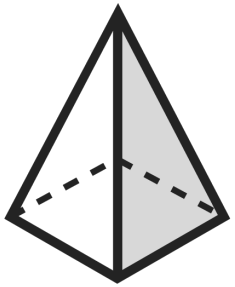

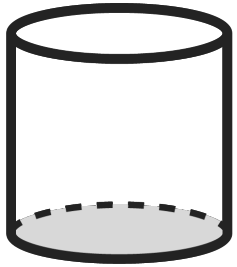

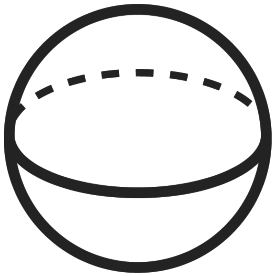

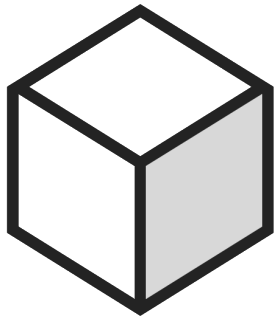

Directions: Draw a line to the name of each 3D figure.

pyramid cylinder sphere cube cone rectangular prism

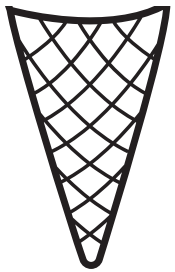
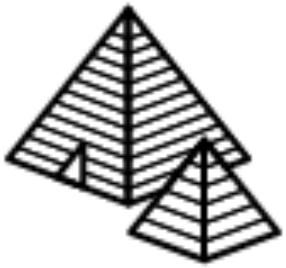
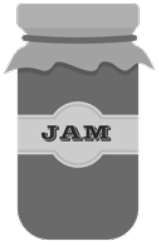

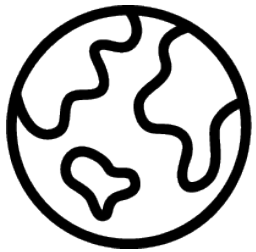
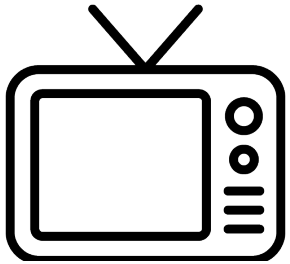
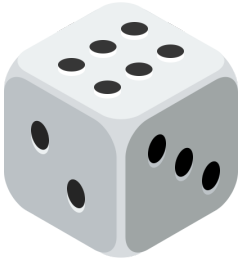

pyramid cylinder sphere cube cone rectangular prism