Describe The Shape

Directions: Fill in the blanks. (Example: The rectangle is made up of 3 squares.

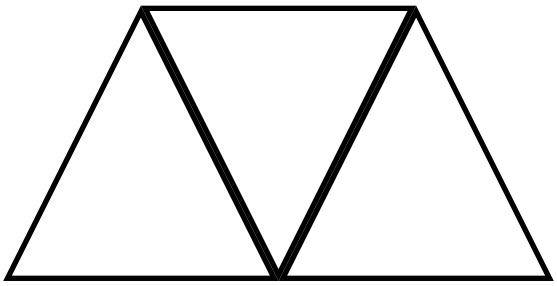

The _____ is made up of ____ _____.

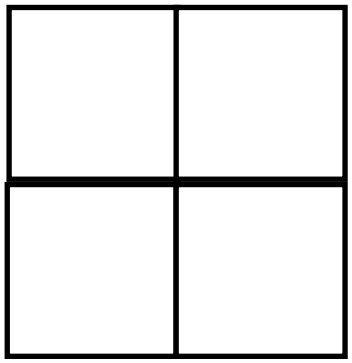

The _____ is made up of ____ _____.

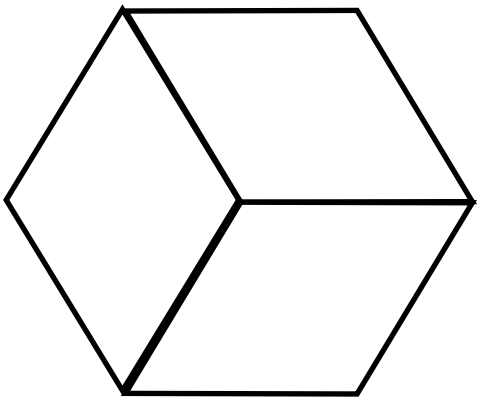

The _____ is made up of ____ _____.

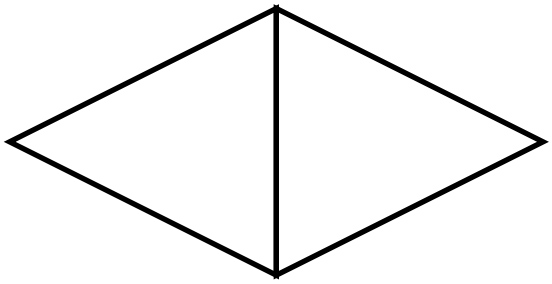

The _____ is made up of ____ _____.