Locate The Fraction

Directions: Partition each number line. Locate and label each fraction.

1.

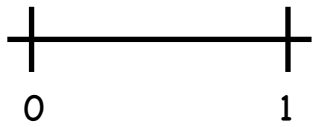

$\frac{1}{4}$

2.

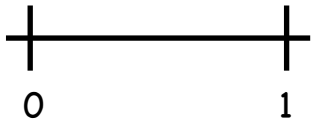

$\frac{1}{8}$

3.

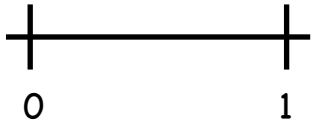

$\frac{1}{3}$

4.

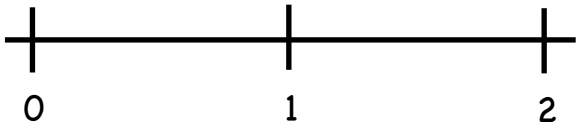

$\frac{1}{4}$

5.

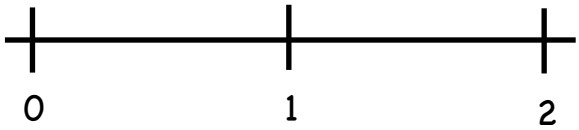

$\frac{1}{6}$

6.

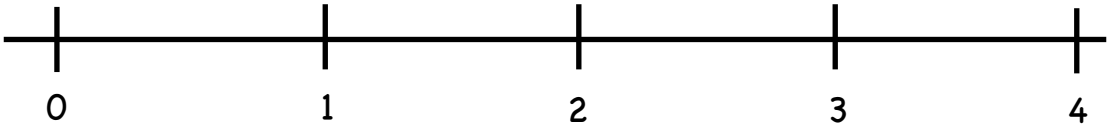

$\frac{1}{8}$